1. Here are four digit cards.

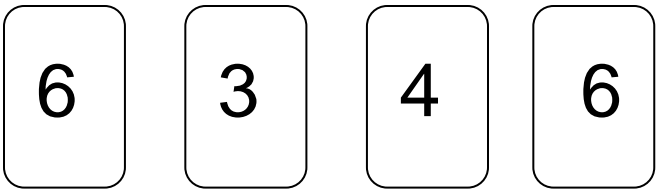

Use all four digit cards to make this sum correct.

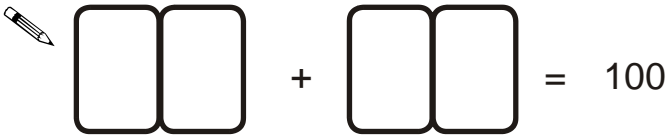

2. Here are four digit cards.

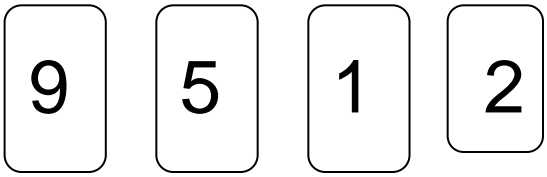

Use each digit card **once** to make the decimal number **nearest to 30**

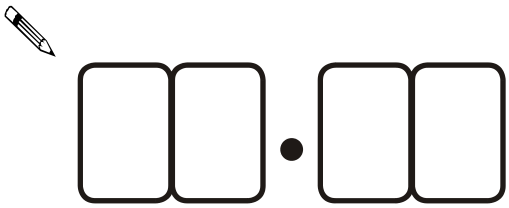

3.

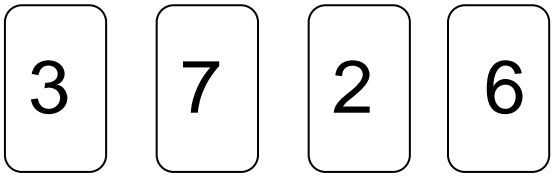

Here are some digit cards.

Write **all** the **three-digit** numbers, **greater than 500**, that can be made using these cards.

One has been done for you.

626 .....

.....

4.

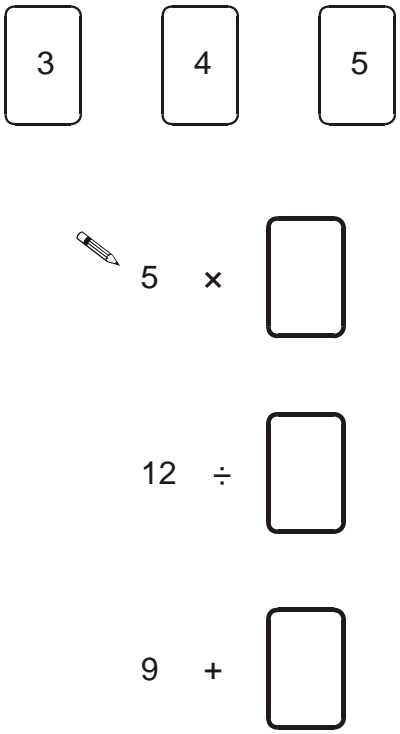

Use **each** number card **once** to make the answer to each calculation an **odd** number.

5.

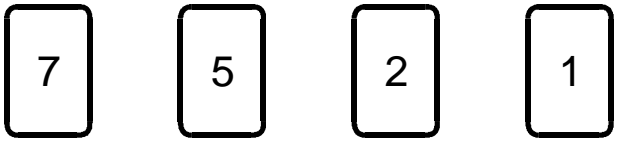

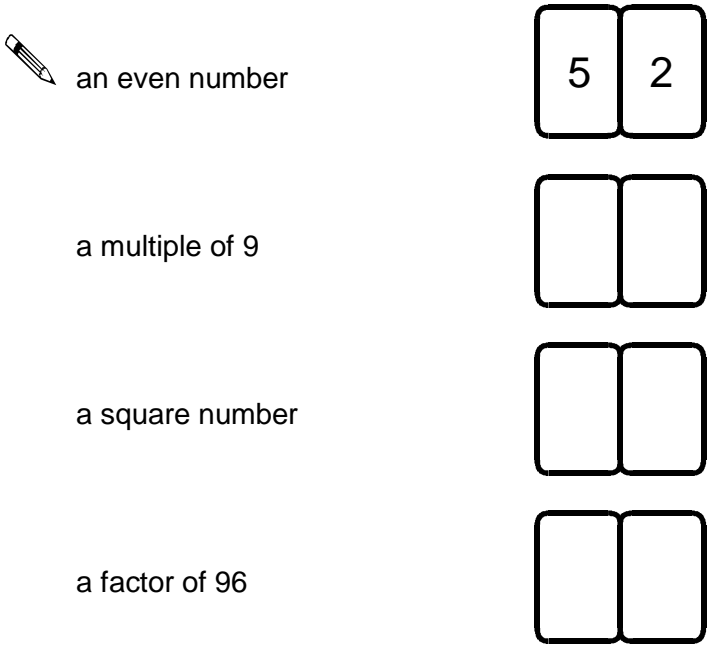

Here are four digit cards.

Choose two cards each time to make the following two-digit numbers.

The first one is done for you.

6.

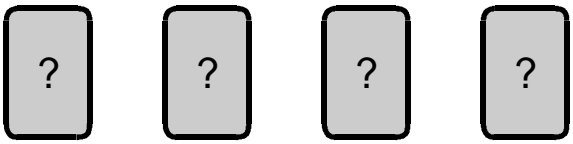

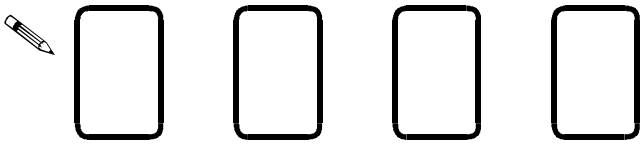

Debbie has a pack of cards numbered from 1 to 20

She picks four different number cards.

Exactly three of the four numbers are multiples of 5

Exactly three of the four numbers are even numbers.

All four of the numbers add up to less than 40

Write what the numbers could be.

7.

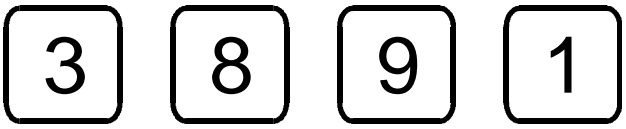

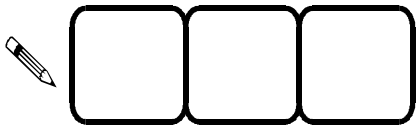

Choose **three** of these number cards to make an **even** number that is **less than 400**